Name Answers Date

Data Analysis Review – Part 2

Problem 1

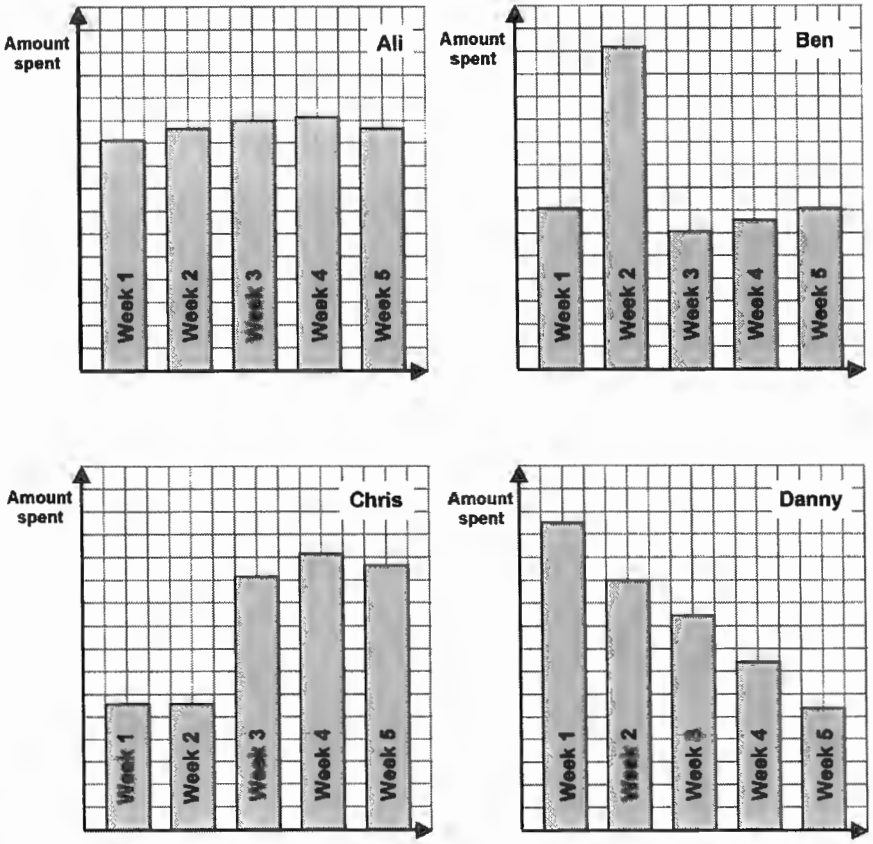

These bar charts show how much money four children, Ali, Ben, Chris and Danny, spent each week for five weeks.

1) This is what the four children said about what they had spent.
Write the correct name next to each statement.

"I spent less and less money each week." Name: Danny

"I spent more in the last three weeks than in the first two." Name: Chris

"I spent about the same amount each week except one week when I bought an expensive present for my sister." Name: Ben

"I spent about the same amount each week." Name: Ali

2) a) Which child spent the most money in the first week? Name: Danny

b) Which child spent the most money altogether? Name: Ali

Show how you know.

I made each grid line equal to 1. then I counted how tall each bar was for each person.

3)

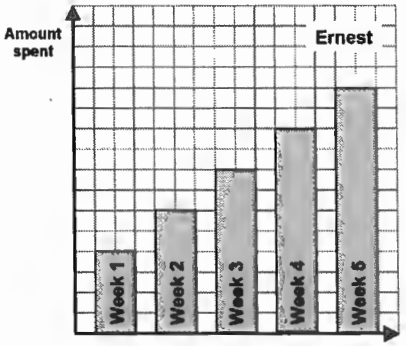

This bar chart shows how much Ernest spent during the five weeks. Write a description to fit Ernest's bar chart.

Each week Ernest's spending increases

Problem 2

Mrs. Campbell wanted students to decrease the amount of time they watched television. She wrote a series of letters to parents describing activities their children could do rather than watch television.

Mrs. Campbell asked the students to report the number of hours they watched television, both during the week before their parents received the letters and the week after. The information she gathered is displayed in the stem-and-leaf plots below.

Each plot indicates the number of hours each of her 26 students watched television for the week.

Week Before Letters

Hours	
0	0
1	0 2 3 8 8 9
2	0 1 2 3 4 4 6 8
3	0 1 1 2 3 5 5 7 8
4	0 1

Week After Letters

Hours	
0	0 5 8 9
1	0 0 1 2 3 3 5 8 8 9
2	1 2 2 6 7 9
3	1 1 2 5 8
4	1

18.5

Key

1	0 = 10

1) Describe the shapes of the stem-and-leaf plots before and after the letters.

Before the letters, there were more students watching between 20-30 hrs. After the letter, more watched 10-20 hours

2) Find the ranges before and after the letters.

Before 41 After 41

3) Find the medians before and after the letters.

Before 25 After 18.5

Problem 3

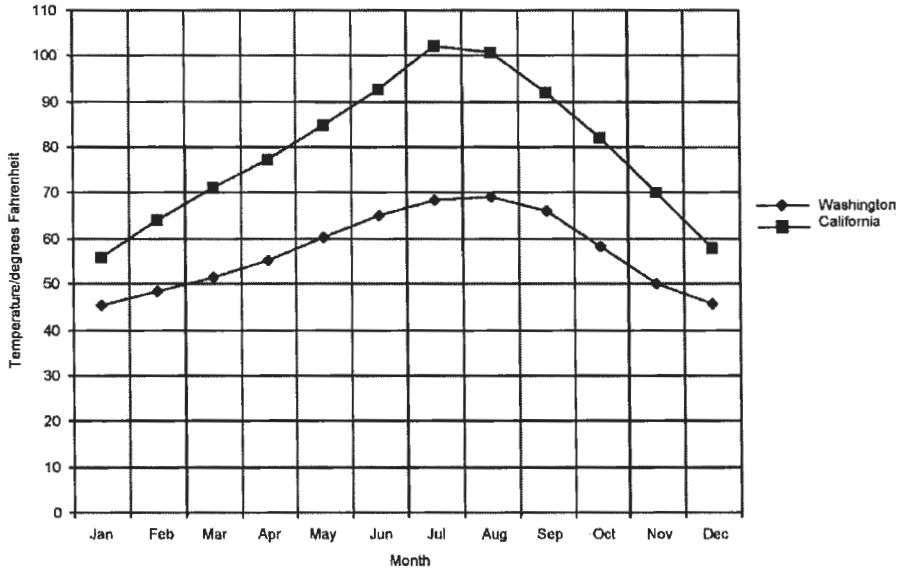

This graph shows the average highest temperatures for each month of the year for one place in Washington and one place in California.

1) Write a statement about what is the same in the two sets of temperatures.

Both temperatures are lowest in Jan. & Dec and get much warmer in June-August.

2) Write a statement about what is different in the two sets of temperatures.

The average temperature is always higher in California each month

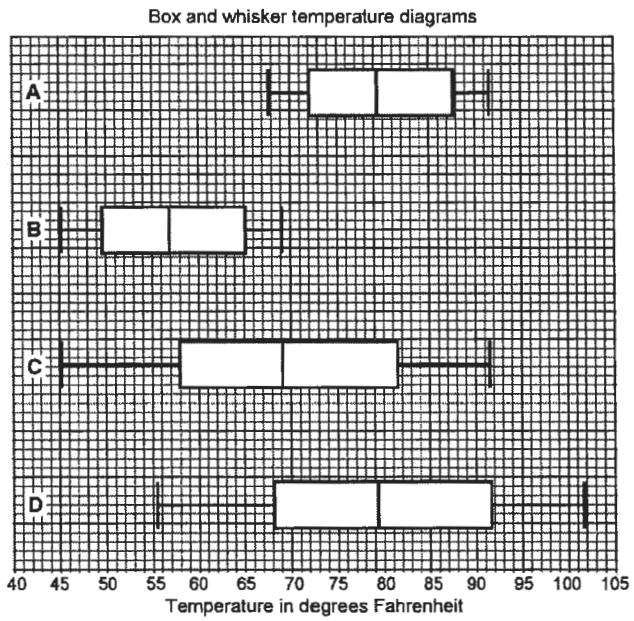

3) Which of the four box diagrams shows the Washington temperatures? B

Explain how you decided.

I used the minimum and maximum values and matched them with the lowest temp. and highest temp.

4) Which of the four box diagrams shows the California temperatures? D

For which months of the year is the monthly temperature for California between the upper and the lower quartiles? Explain how you figured it out.

March - June. because the lower quartile is about 68° and the upper quartile is about 92° which matches the temps. for March - June.

Problem 4

In Lake City, boys in the 8th grade were also surveyed. The results of this survey are shown in the circle graph below.

1)

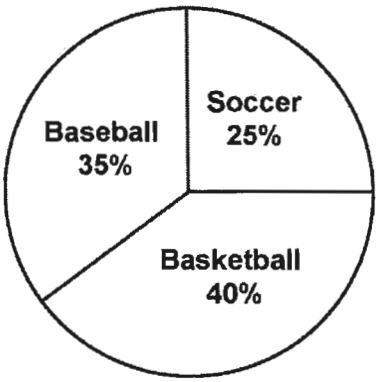

Seventy-two boys liked basketball best. How many boys were there in the 8th grade survey? 180
Show your calculations.

The 8th grade baseball teams from Lake City and Appleton plan to play a game.

Luis has seen a survey of Appleton's 8th grade boys' favorite sports. The survey shows that 50% of them like baseball best.

Luis says that this will not be fair because more boys in Appleton like baseball best, so there will be more boys to choose from for the team.

Kyle says he thinks Luis is wrong.

2) Explain why Luis might be wrong in thinking that more boys prefer baseball in Appleton than in Lake City.

If there are not many boys in Appleton then 50% may not be a large number. Example: If there are only 20 boys in Appleton, then there would only be 10 boys on the team.

Problem 5

Explain why the data display is misleading.

1)

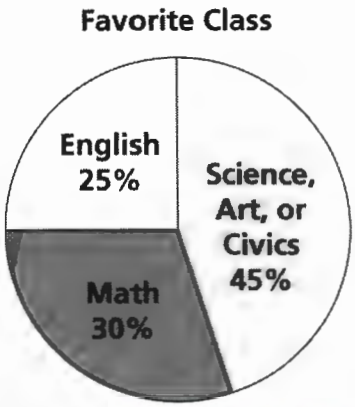

Science, Art, and Civics are grouped together

2)

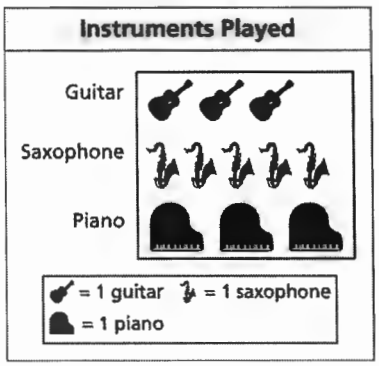

It seems that there are the same number of saxophones and pianos, this is due to the fact that the piano images take so much room because they are wider.

Problem 5

You randomly survey students about whether they ate or skipped lunch and breakfast. The results of the survey are shown in the two-way table

		Breakfast		
		Ate	Skipped	Total
Lunch	Ate	40	12	52
	Skipped	8	0	8
	Total	48	12	60

1) How many students in the survey skipped breakfast but ate lunch?

12

2) How many of the students in the survey ate lunch?

52

3) How many students were surveyed?

60

4) What percent of students skipped breakfast but ate lunch?

20%